Count in tenths

1

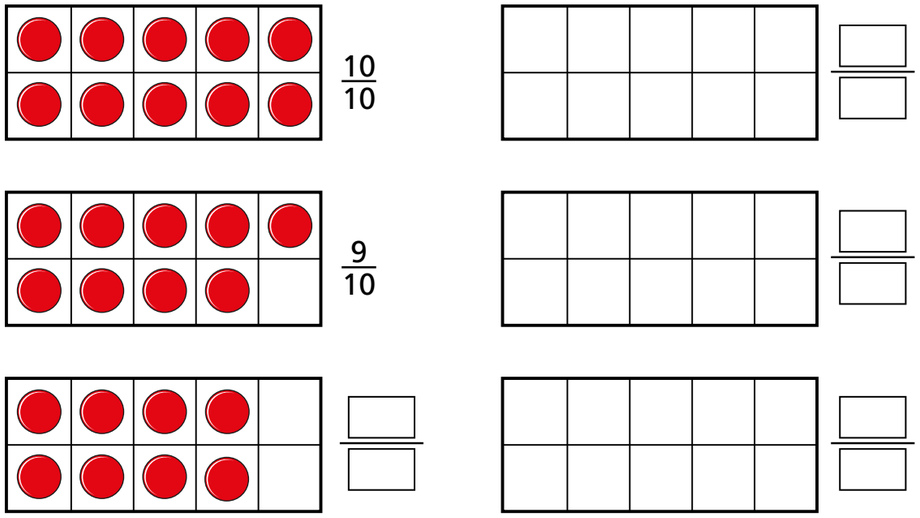

Continue the sequence.

2

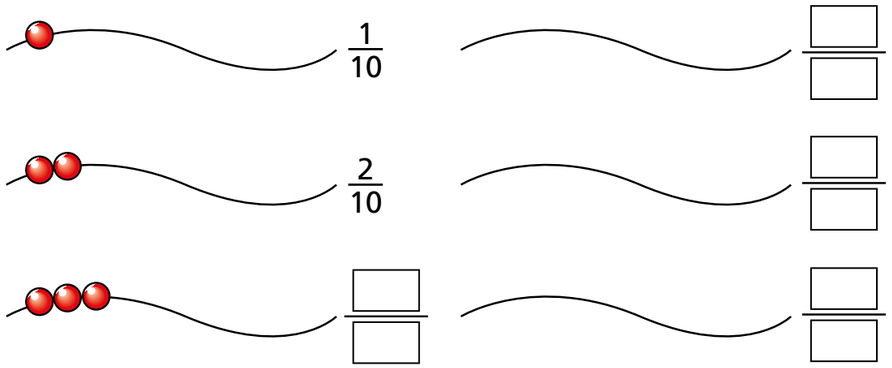

Continue the sequence.

3 Write the missing fractions in each sequence.

a)

$\frac{1}{10}$	$\frac{2}{10}$		$\frac{4}{10}$	
$\frac{6}{10}$	$\frac{7}{10}$		$\frac{9}{10}$	$\frac{10}{10}$

b)

$\frac{10}{10}$	$\frac{9}{10}$		$\frac{7}{10}$	
$\frac{5}{10}$			$\frac{2}{10}$	$\frac{1}{10}$

4

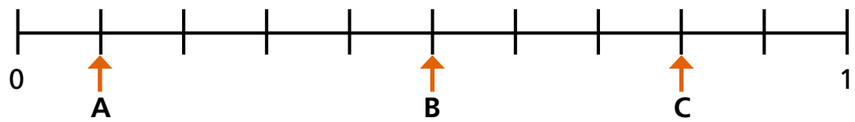

What fraction is each arrow pointing to?

A = ☐ B = ☐ C = ☐

© White Rose Maths 2019

5 Write the fractions in the correct places on the number lines.

a)

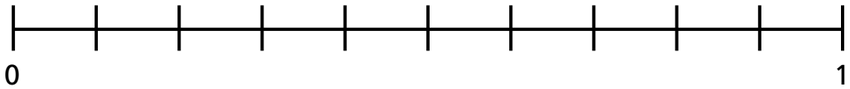

$\frac{5}{10}$ $\frac{9}{10}$ $\frac{3}{10}$ $\frac{10}{10}$

b)

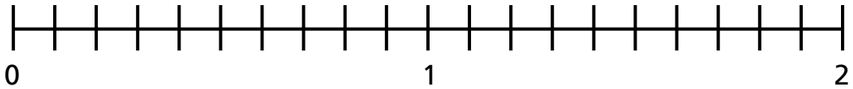

$\frac{6}{10}$ $\frac{14}{10}$ $\frac{18}{10}$

6 Draw and label arrows to estimate the position of the fractions on the number lines.

a)

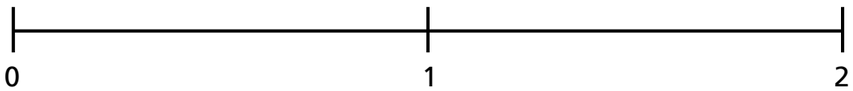

$\frac{5}{10}$ $\frac{15}{10}$ $\frac{20}{10}$

b)

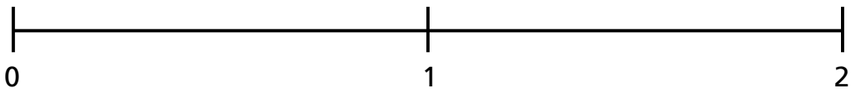

$\frac{3}{10}$ $\frac{11}{10}$ $\frac{19}{10}$

7

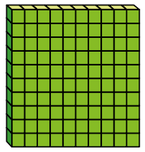

= one whole

What number is represented in each picture?

a)

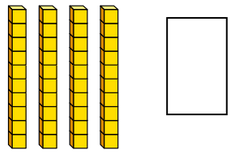

c)

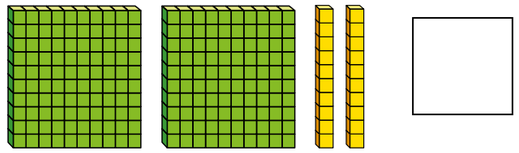

b)

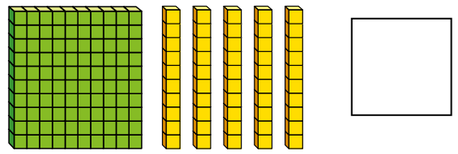

8

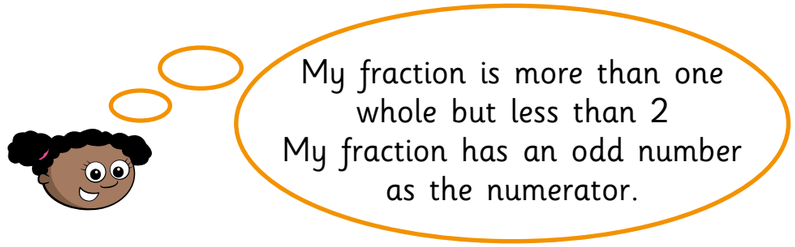

Whitney is thinking of a fraction.

What could Whitney's fraction be?

List all the possible fractions.

Compare answers with a partner.

© White Rose Maths 2019